Esercizio n.2 Capitolo VI

Scrivi la natura degli accordi realizzati qui sotto e la loro corrispondente numerazione:

Esempio:

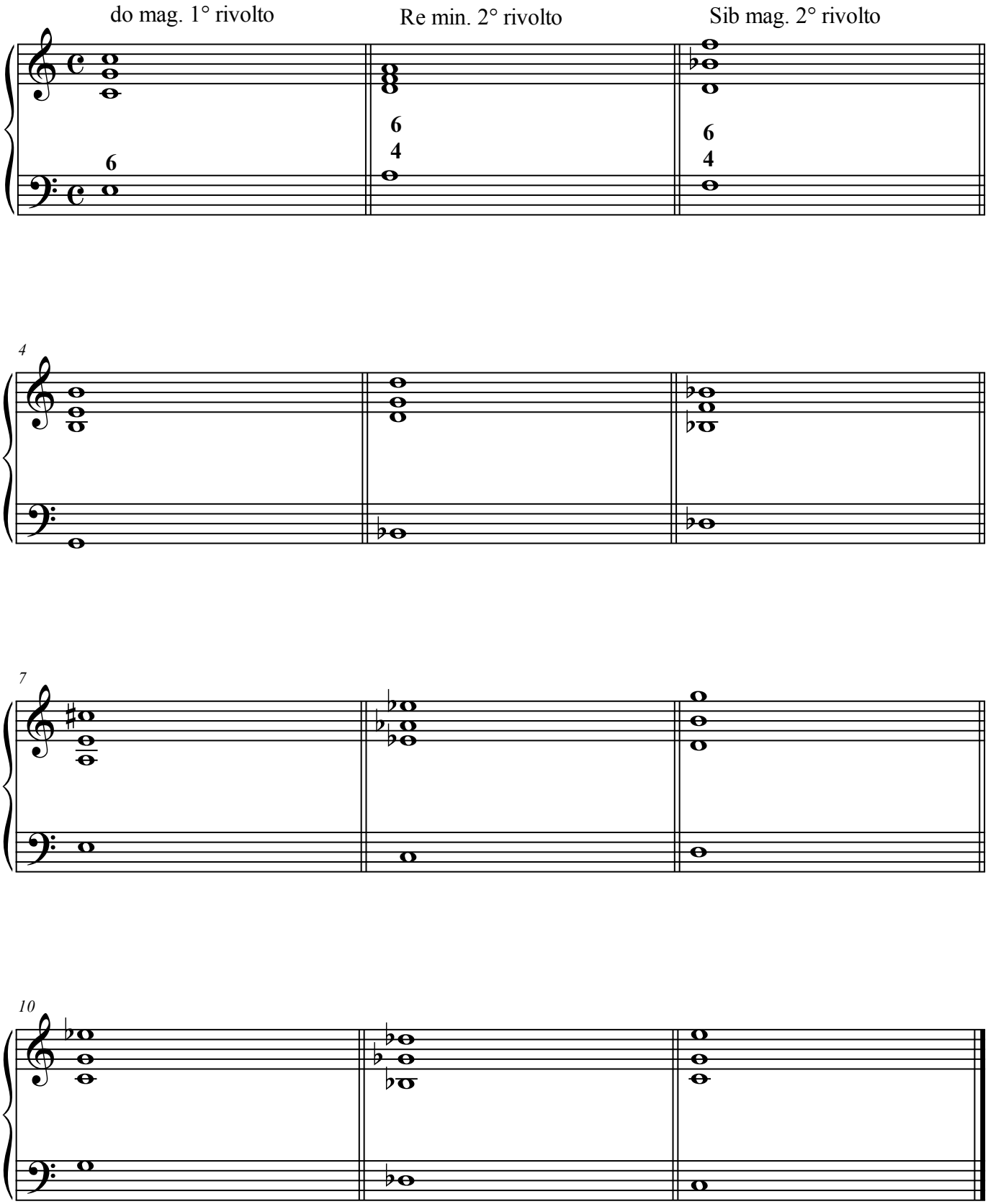

Azemoon